Name: _____

Different Types of Clouds

Draw a line to match each type of cloud shown in the diagrams to their correct names

1

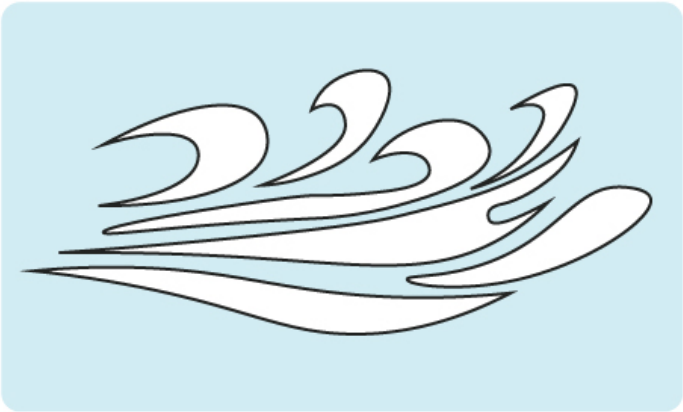

A. Cumulus

2

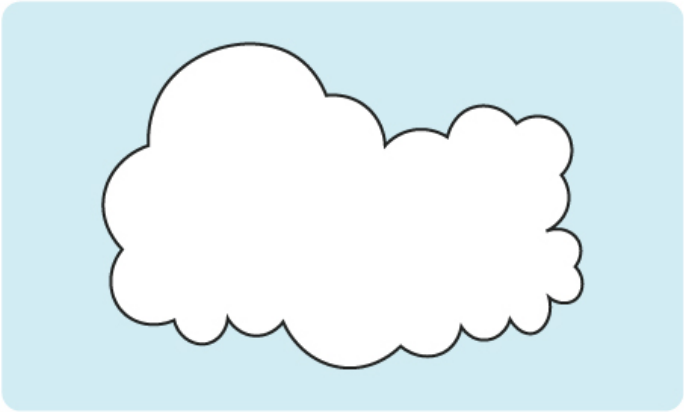

B. Nimbus

3

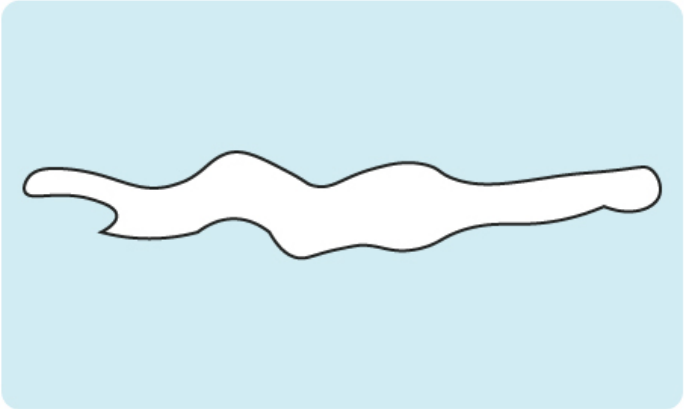

C. Cirrus

4

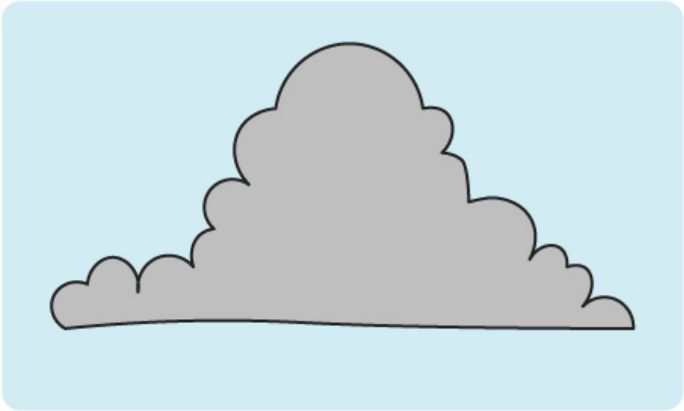

D. Stratus

ScienceFacts.net

Name: _____

Different Types of Clouds

Draw a line to match each type of cloud shown in the diagrams to their correct names

1

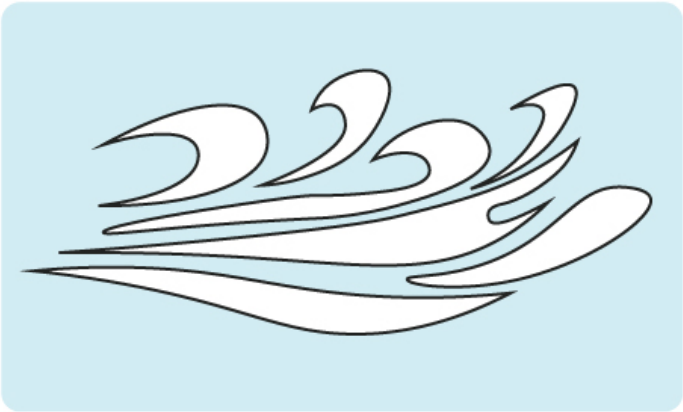

2

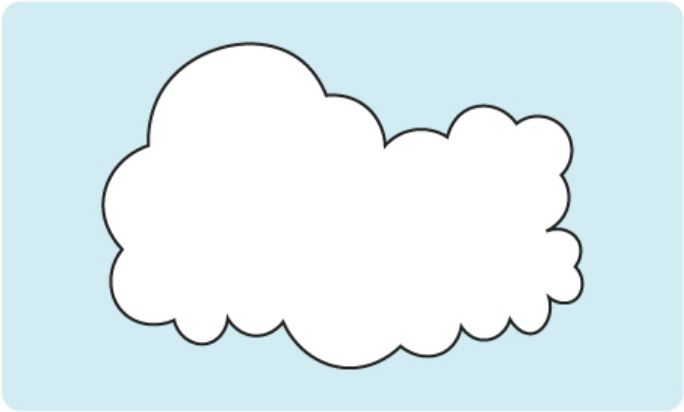

3

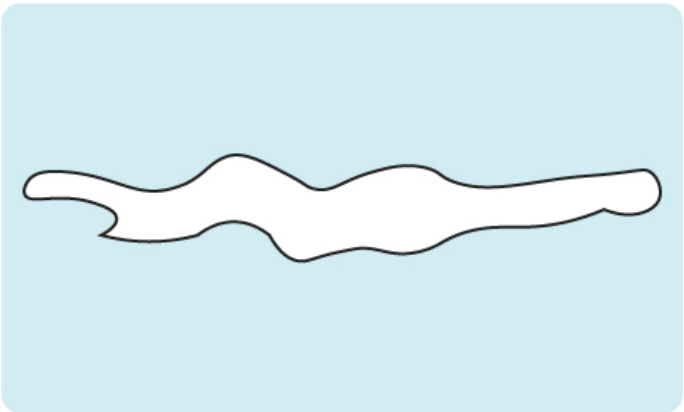

4

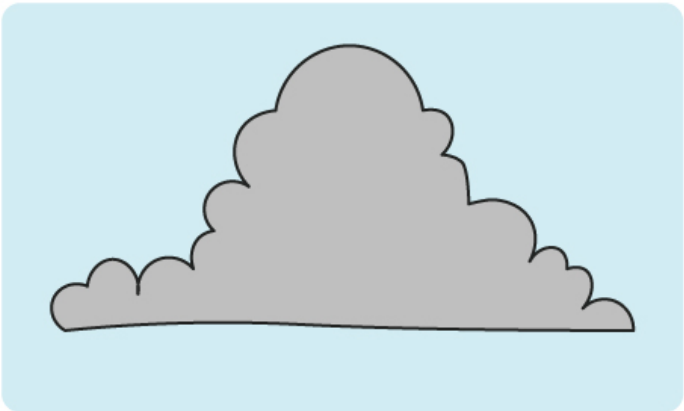

A. Cumulus

B. Nimbus

C. Cirrus

D. Stratus

ScienceFacts.net