






















Types of Clouds Worksheet

Write the name of the clouds in the given spaces

<p>45,000 feet</p> <p>High-level</p>	 _____	 _____			
<p>20,000 feet</p> <p>Mid-level</p>	 _____	 _____	 _____		
<p>6,500 feet</p> <p>Low-level</p>	 _____	 _____	 _____	 _____	 _____

Types of Clouds Worksheet

Write the name of the clouds in the given spaces

45,000 feet		
High-level	<u>Cirrus</u>	<u>Cirrostratus</u>
		
	<u>Cirrocumulus</u>	
20,000 feet		
Mid-level		<u>Altostratus</u>
	<u>Altostratus</u>	
		
6,500 feet		
Low-level	<u>Cumulus</u>	<u>Cumulonimbus</u>
		
	<u>Stratocumulus</u>	<u>Stratus</u>