WORKSHEET ON FOOD WEB

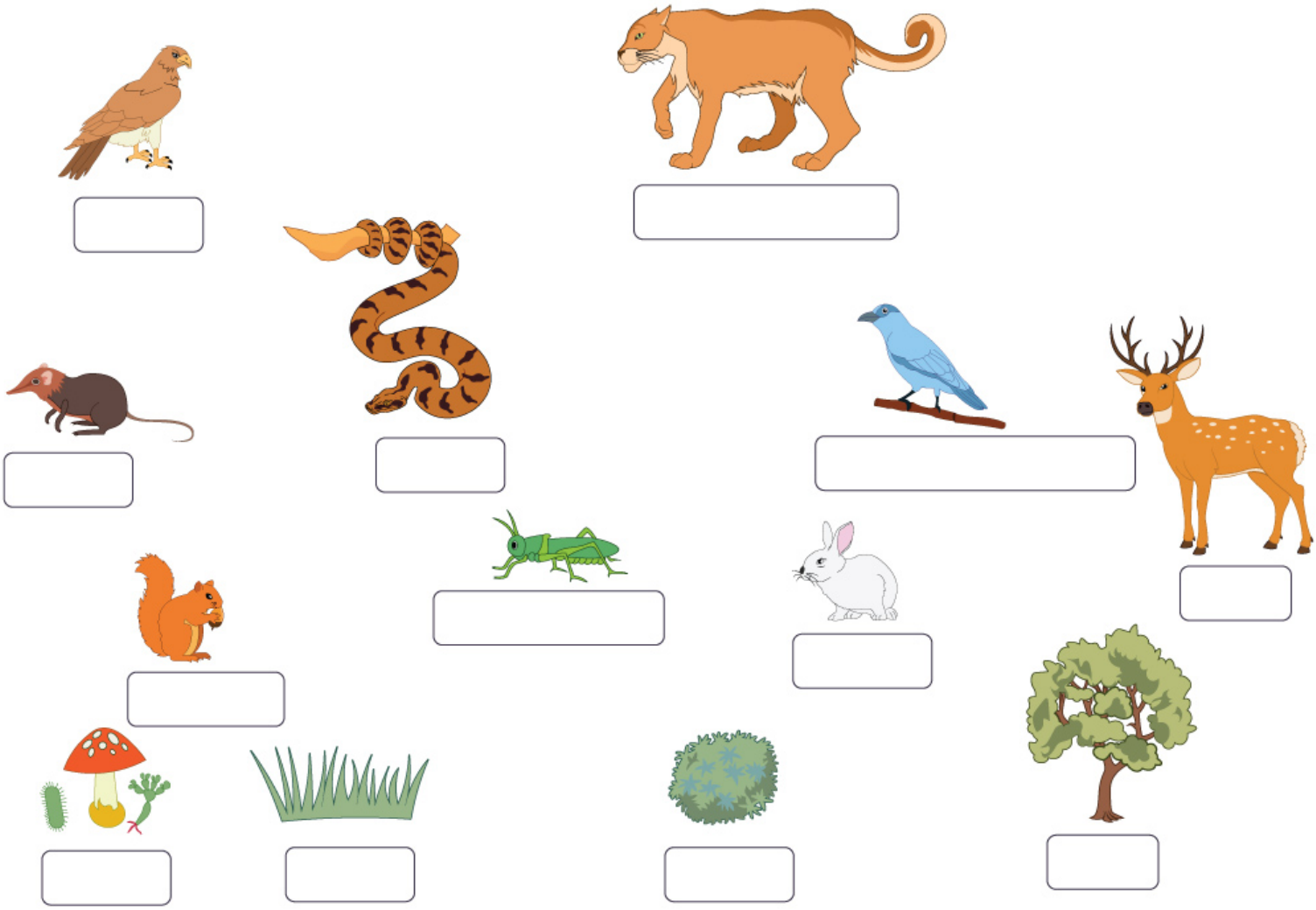

~ Name the food web organisms and complete the illustration. ~

① List the names of herbivores in the food chain.

_____

② List any two secondary consumers in the food chain.

_____

③ List any two quaternary consumers in the food chain.

_____

Name: _____ Date: _____

ScienceFacts.net

WORKSHEET ON FOOD WEB

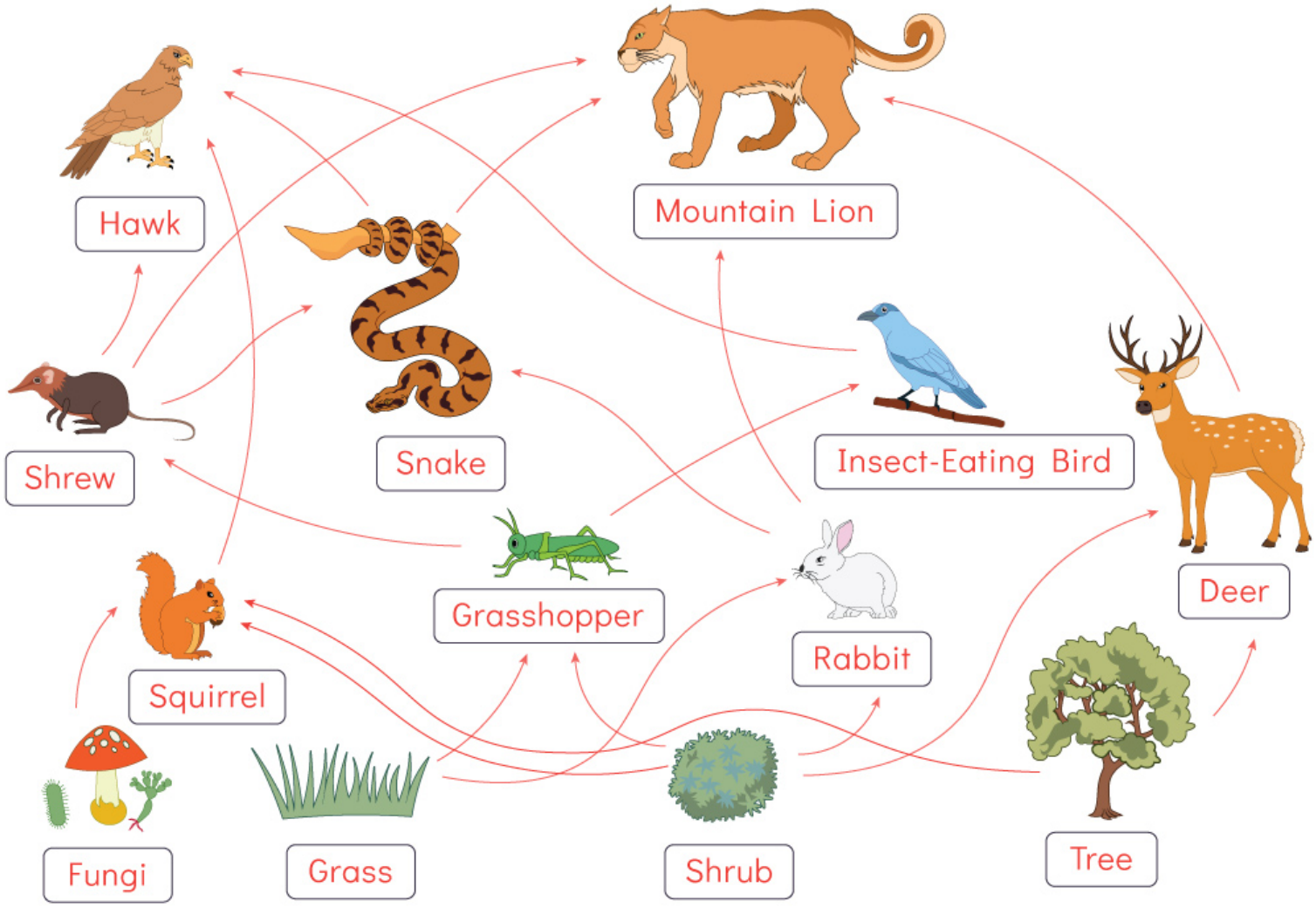

① List the names of herbivores in the food chain.

Squirrel, grasshopper, rabbit, and deer

② List any two secondary consumers in the food chain.

Shrew and insect-eating bird

③ List any two quaternary consumers in the food chain.

Hawk and mountain lion

Name: _____ Date: _____

ScienceFacts.net